Anthony Colins Institute
Educational Development

Shape puzzle

Find the remaining totals and fill in the answers.

▲	♣	▲	●	
♣	●	♣	▲	25
●	●	●	●	20
▲	♣	♣	▲	
			26	

What is the value of these shapes?

▲ ♣ ●